Name:

Division - 7's

Date:

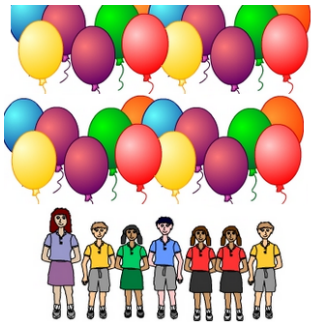

1 Share 21 balloons between 7 children. How many balloons each?

A: 3

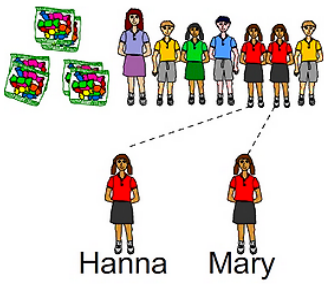

2 First, 28 sweets are shared between 7 children. Hanna gives her share to her sister Mary. How many sweets does Mary now have?

A: 8

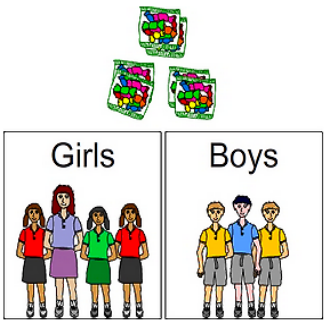

3 35 sweets are shared between 7 children (see picture). How many sweets did the boys get altogether?

A: 15

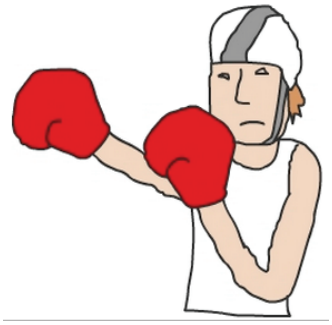

4 The 21 minute boxing event is divided into 7 equal rounds. How many minutes each round?

A: 3

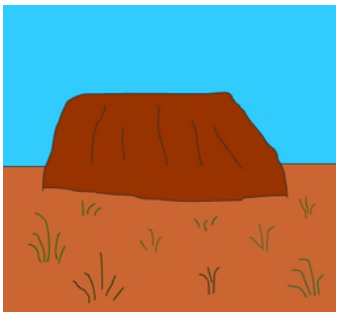

5 63 people in a tour group visited Uluru, Australia. They were divided into 7 equal groups for their guided **tour**. How many people in each group?

A: 9

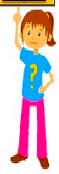

6 Both sides of the equation need to be equal. What is the missing number?

$24 \div 3 = 56 \div \_\_$

A: 7

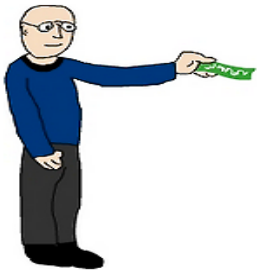

7 Share $49 between 7 people. How much do they each get?

A: 7

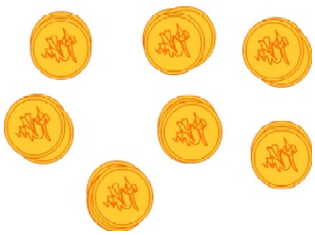

8 Magda has 21 coins. She places them in 7 equal piles. How many coins in each pile?

A: 3

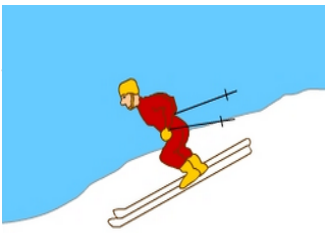

9 A skier needs to train for 21 hours over 7 days If he wants to train the same number of hours each day, how many hours a day must he train?

A: 3

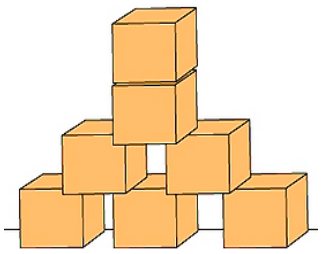

10 Each box contains 20 dictionaries. The combined weight of all the boxes is 49 kg. What's the weight of each box?

A: 7

COPYRIGHT STUDYLADDER