Name: _____

Date: _____

Parts of a Circle

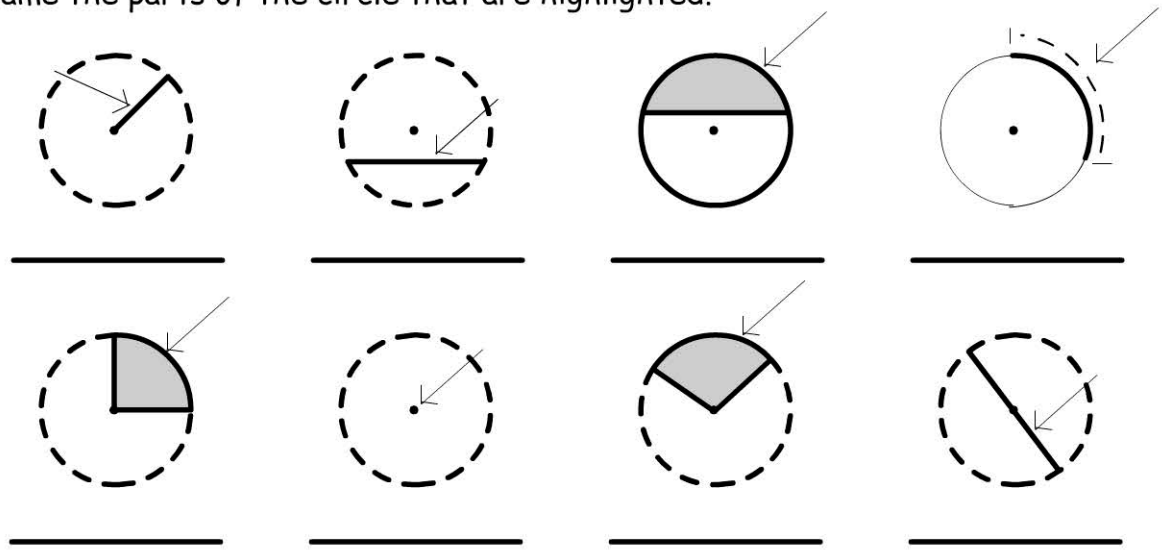

Name the parts of the circle that are highlighted.

Angles at Intersecting Lines

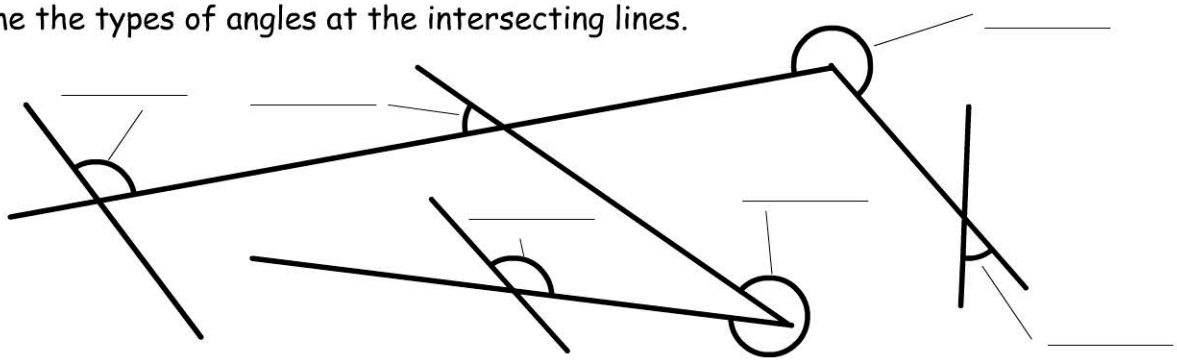

Name the types of angles at the intersecting lines.

Two Dimensional Shapes

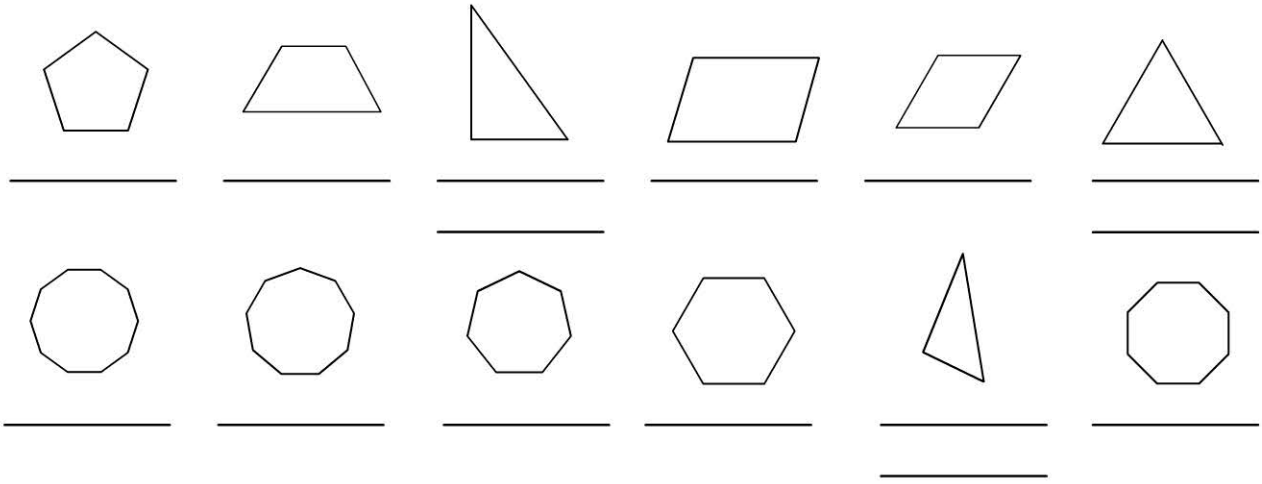

Name these shapes

octagon, rhombus, parallelogram, right-angle triangle, trapezium, heptagon, decagon, scalene triangle, equilateral triangle, pentagon, nonagon, hexagon,

Copyright 2013 © Studyladder