Name:

Multiplying by 10 or 100: Activity 1

Date:

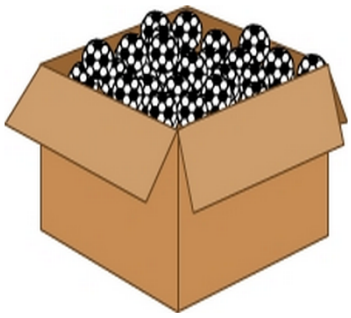

1 There are 125 balls in each box. How many balls in 10 boxes?

A:

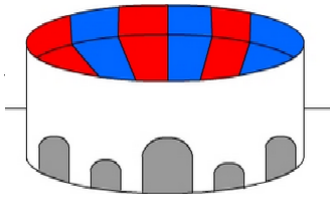

2 The stadium has 855 seats in each section. If there are 100 sections, how many seats in the stadium?

A:

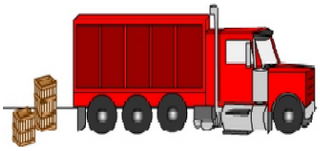

3 Each crate weighs 86 kg. What is the TOTAL weight of the truck's load that comprises of 100 crates? Answer in kilograms.

A:

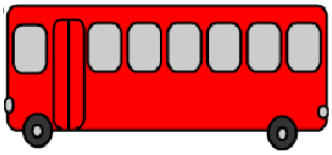

4 The bus shown has a seating capacity of 58 passengers. What is the maximum number of seated passengers 10 bus loads can carry?

A:

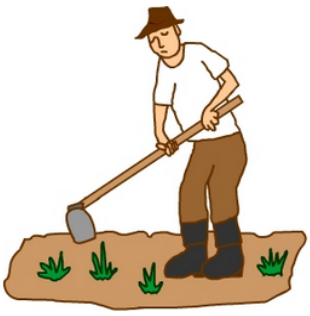

5 Jack planted 87 rows of lettuces. He planted 100 lettuces in each row. How many lettuces did he plant?

A:

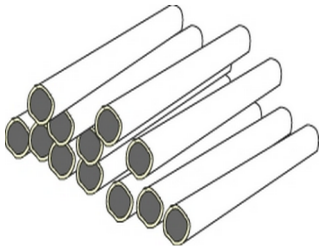

6 To complete an order, a pipe manufacturing plant made 100 pipes a day for 48 days. How many pipes were made?

A:

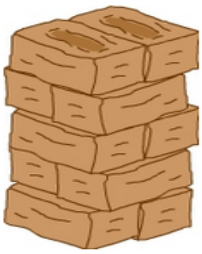

7 At the building site there are 74 stacks, with 10 bricks in each stack. How many bricks altogether at the site?

A:

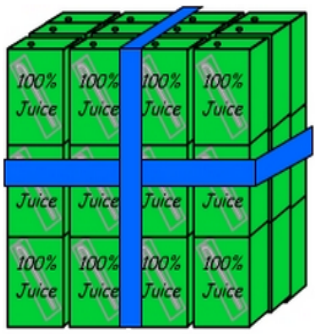

8 Drink cartons are packaged in groups of 36. 10 packages are delivered to a supermarket. How many drink cartons did the supermarket receive?

A:

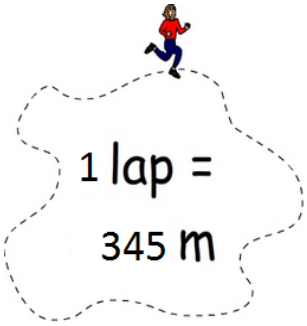

9 Freda ran 10 laps of a 345 m track. How far did she run?

A:

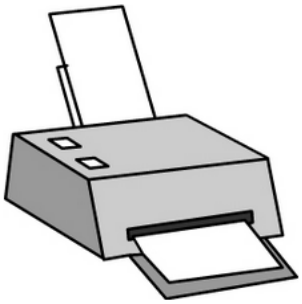

10 The printer shown can print 265 pages per hour. How many pages can it print in 10 hours?

A:

COPYRIGHT STUDYLADDER