Name: _____

1)

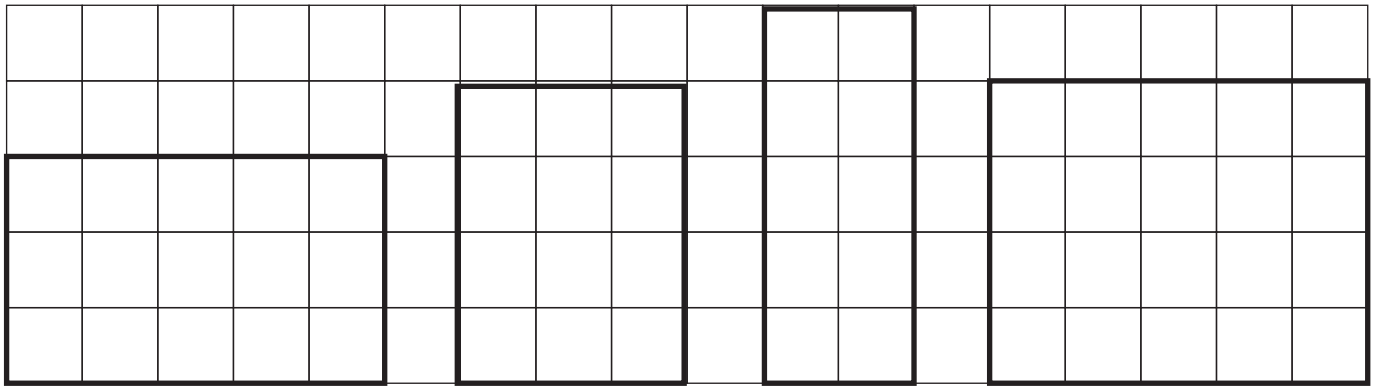

Which shape has the greatest perimeter?

2)

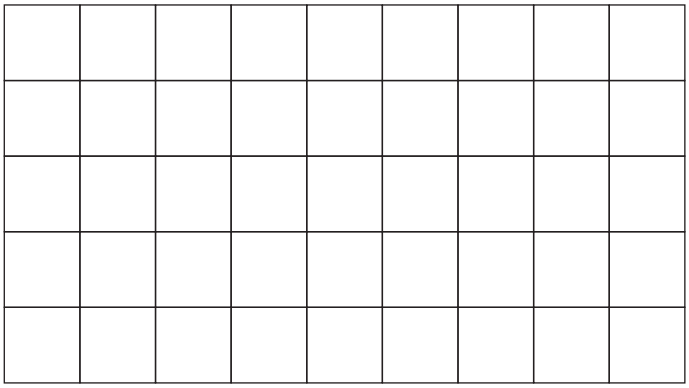

Draw a square with a perimeter of 16 centimetres.

3)

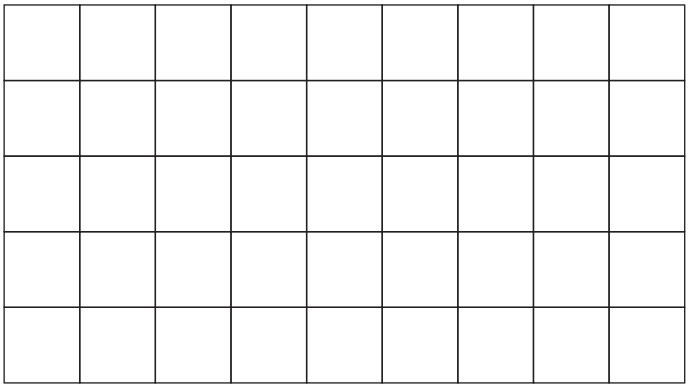

Draw a rectangle with a perimeter of 18 centimetres.

4) Calculate the perimeter of each shape.

**not to scale

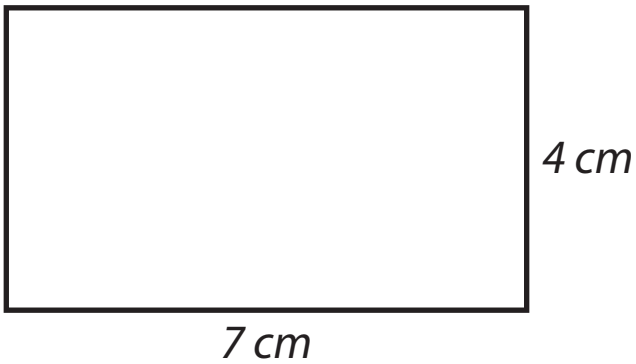

perimeter = _____ cm

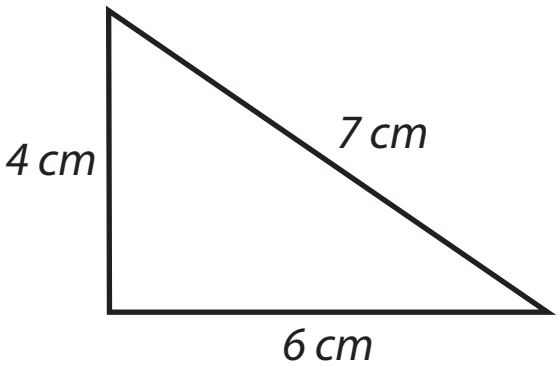

perimeter = _____ cm

COPYRIGHT STUDYLADDER

Name: _____

5)

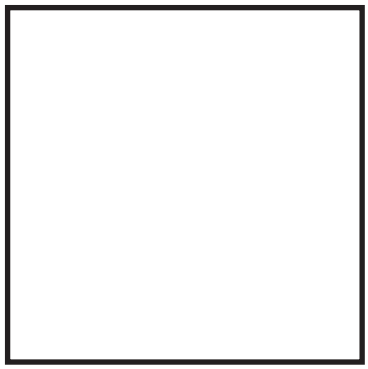

What is the perimeter of the square?

perimeter = _____ cm

6)

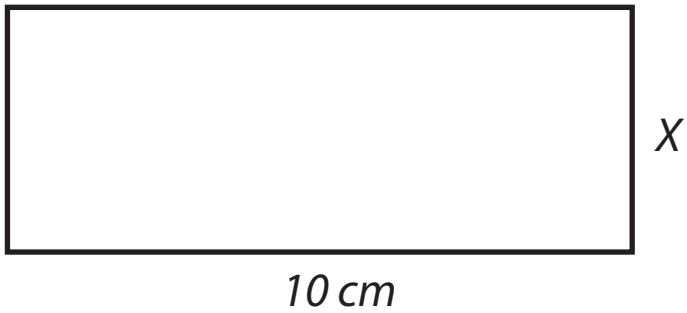

The rectangle has a perimeter of 28 centimetres. What is the length of the side marked 'X'? _____

**not to scale

7)

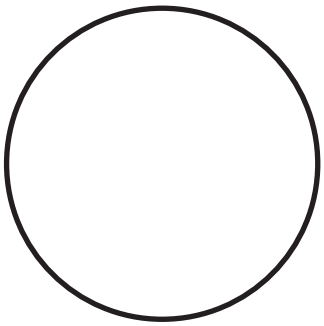

Using a ruler and a piece of string, explain how you could measure the circumference of this circle.

_____

_____

_____

_____

8)

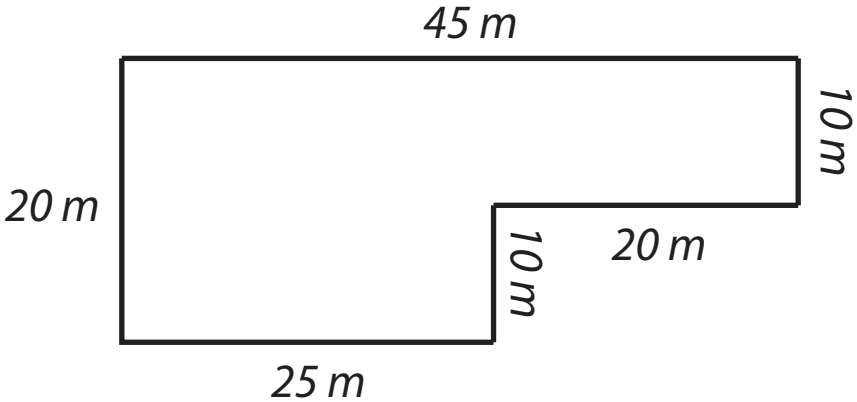

The dimensions of Terry's yard are shown.

**not to scale

a) What is the perimeter of Terry's yard? _____ m

b) Terry wants to build a fence around the yard's perimeter. How much will it cost if fencing costs $10 per metre? _____

COPYRIGHT STUDYLADDER