Name:

Dinosaur Maths

Date:

1

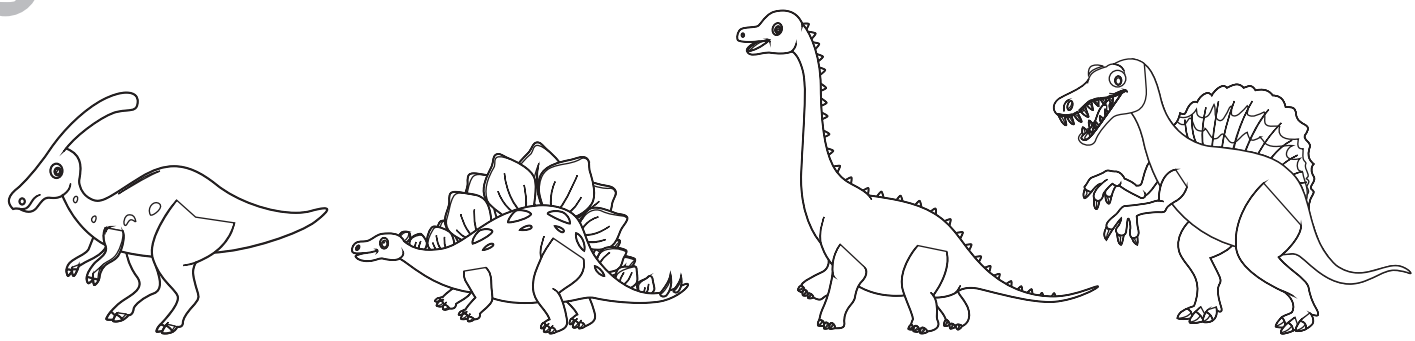

Order these dinosaurs from shortest to tallest by writing the numbers 1 to 4.

2

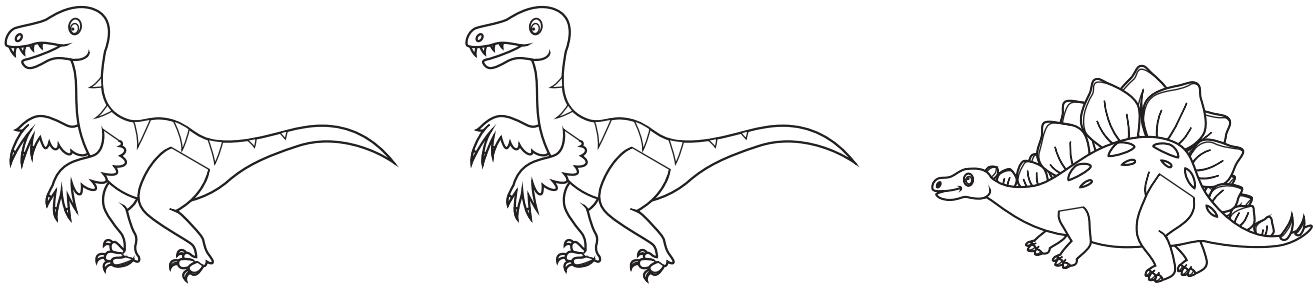

How many legs do these dinosaurs have altogether?

A: _ _ _ _ _ _ _ _

3

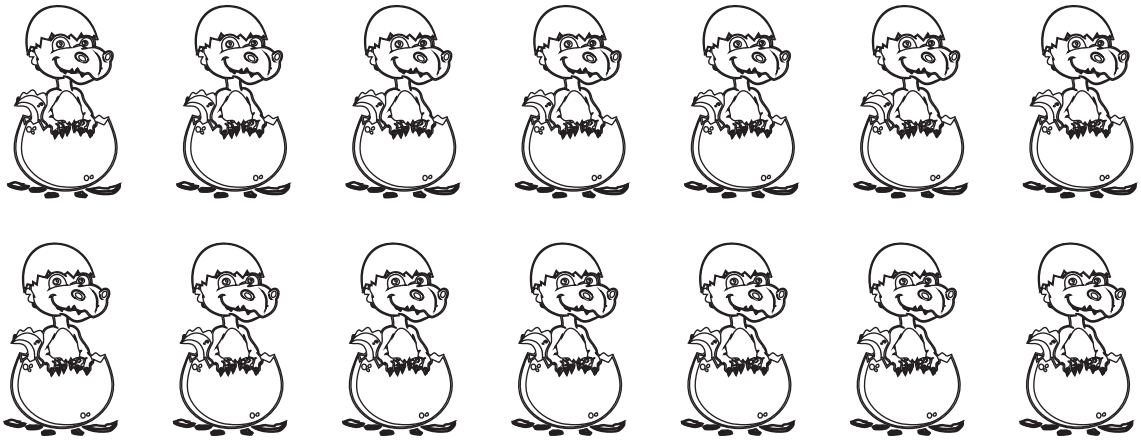

How many hatched eggs are there?

A: _ _ _ _ _ _ _ _

COPYRIGHT STUDYLADDER