Name: _____

1.

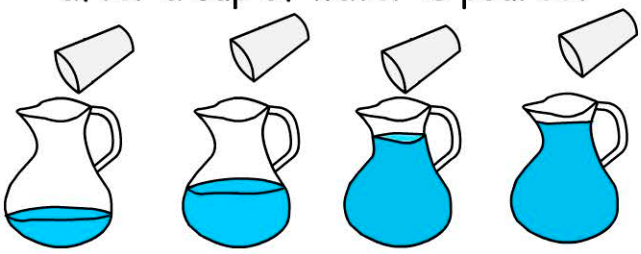

Which shows the correct level after a cup of water is poured?

2.

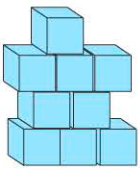

How many cubes in this stack?

3.

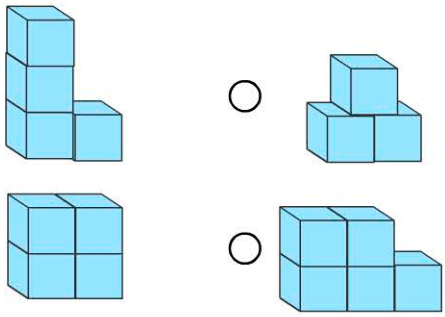

Which model has the greatest volume?

4.

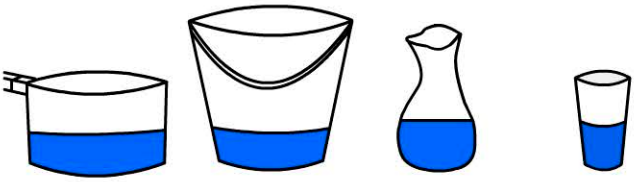

Which container has the most liquid?

5.

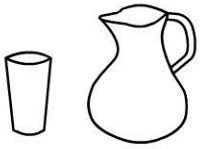

How many glasses of water are needed to fill the jug?

2 4 10 20

6.

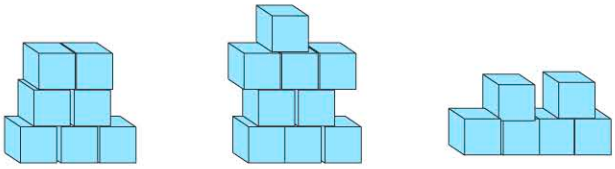

Which model has the least volume?

7.

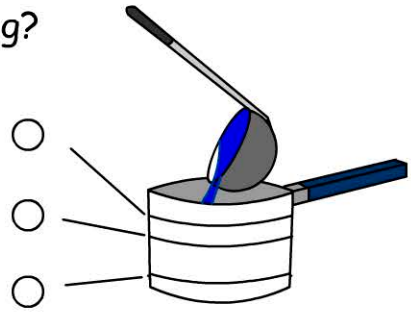

Where will the level reach after pouring?

8.

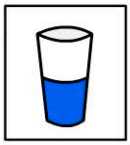

Choose the container that has the same amount of liquid as this container....

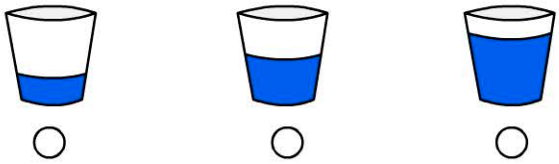

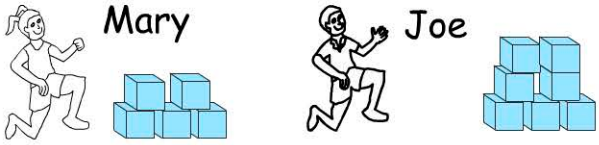

How many more blocks does Joe have?

How many blocks altogether?

Copyright 2013 © Studyladder