Name: Date:

Two more than

Write the number 2 more than each number.

Two more than 6 is 8

Two more than 16 is 18

Two more than 24 is 26

Two less than

Write the number 2 less than each number.

Two less than 11 is 9

Two less than 22 is 20

Two less than 30 is 28

Rows of two

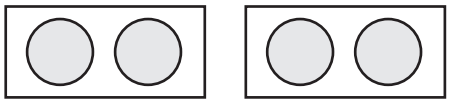

There are 4 circles in 2 rows of 2.

How many circles in 3 rows of 2? 6

How many circles in 5 rows of 2? 10

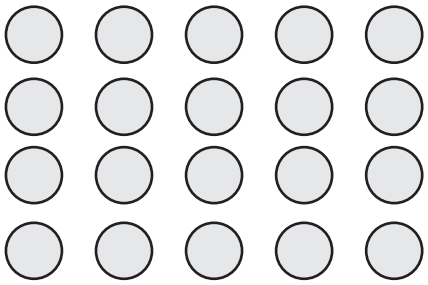

Adding to ten with visual cues

1) 3 + 4 = 7

2) 6 + 3 = 9

3) 8 + 7 = 15

Subtracting with visual cues

1)

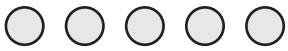

5 - 3 = 2

2)

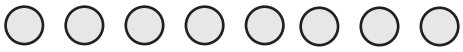

8 - 4 = 4

3)

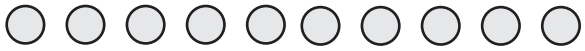

10 - 7 = 3

COPYRIGHT STUDYLADDER

Name: Date:

Counting to 100

Write the next two numbers on each number line

32 33 34 35 36 **37** **38**

56 57 58 59 60 **61** **62**

75 76 77 78 79 **80** **81**

Number chart to 100

Write the missing numbers for each row

21	22	**23**	24	25	26	**27**	28	29	30
41	42	43	44	45	**46**	47	48	49	**50**
61	62	63	**64**	65	66	67	**68**	69	60
91	**92**	93	94	**95**	96	97	98	**99**	**100**

A half

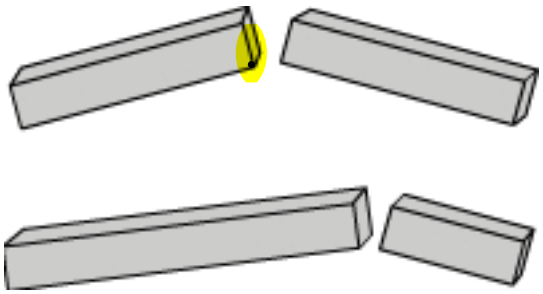

Circle which block is cut in half?

COPYRIGHT STUDYLADDER

Name: Date:

Half groups

Here are 10 circles

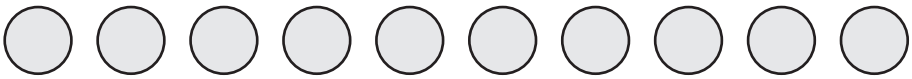

Divide the group of 10 circles in half by drawing them in the boxes.

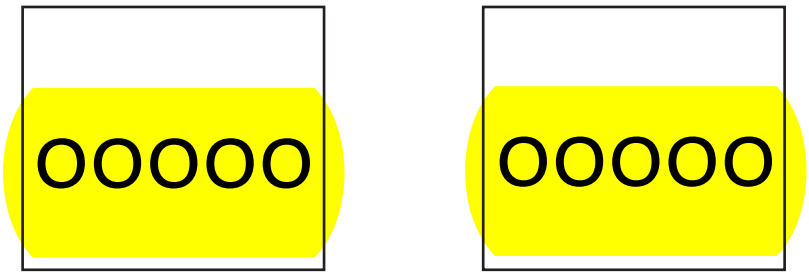

Tell the time - hours

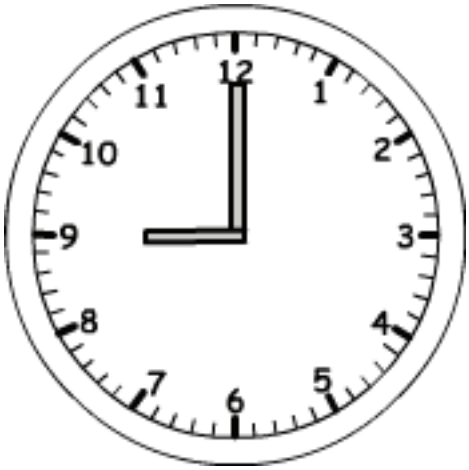

What time is shown on each clock?

9.00

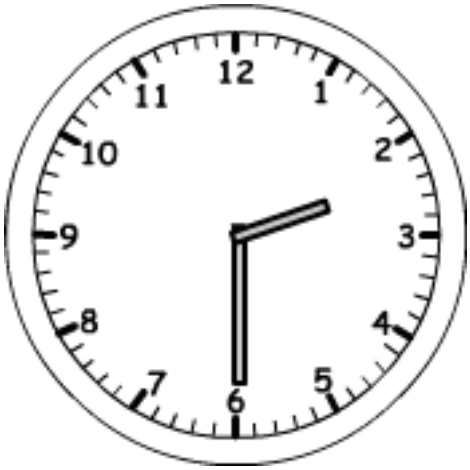

2.30

Length using informal units

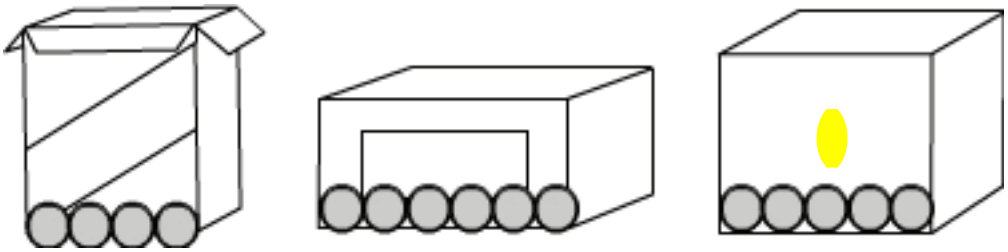

The width of three boxes is measured using coins.
Circle the box which is equal in length to 5 coins?

COPYRIGHT STUDYLADDER

Name: Date:

Volume using informal units

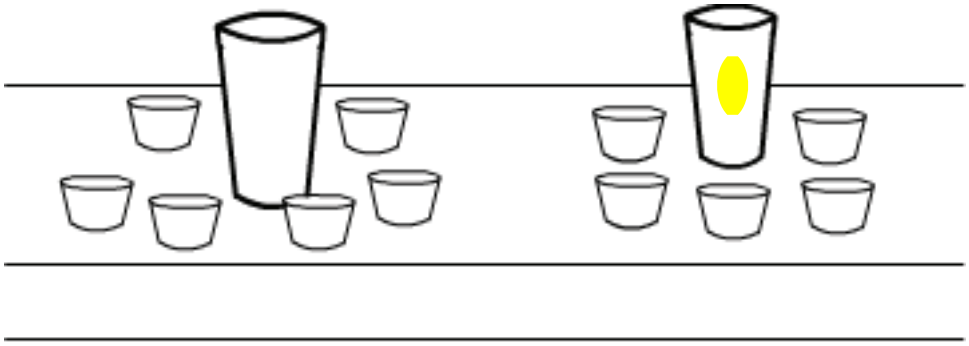

The number of small measuring cups used to fill each glass are on the table.
Which glass has a capacity equal to 5 measuring cups?

Mass using a balance scale

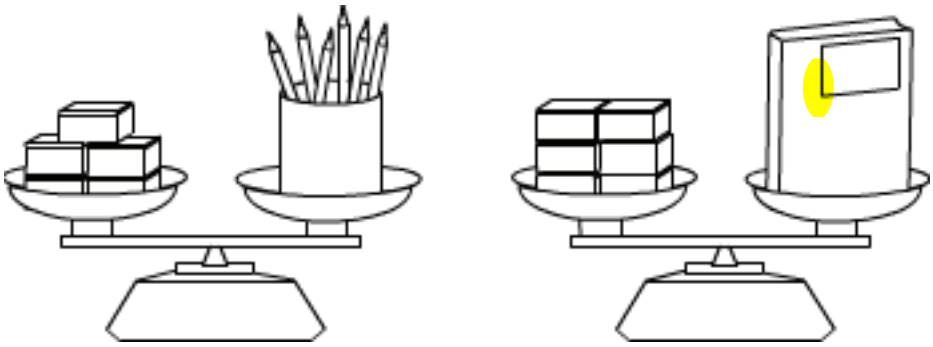

Identical blocks are used to weigh two objects.
Circle which has more mass.

Classify 2D shapes

Circle the shape that doesn't belong with the group

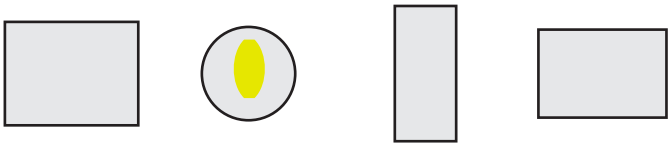

How many triangles can you see?

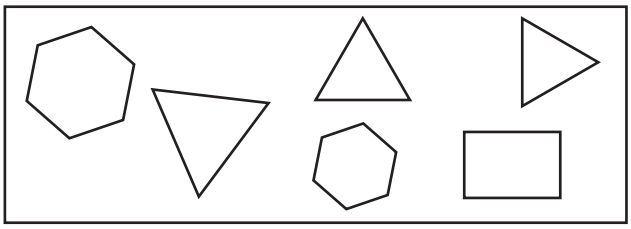

3 *triangles*

COPYRIGHT STUDYLADDER